DELHI PUBLIC SCHOOL JAGDALPUR

(Under the aegis of the DPS Society, New Delhi)

CBSE Affiliation No: 3330192 School Code: 15067

Holiday Homework & Enjoyment Sheet (2024-25)

Class-III

Name: _____ Roll No. _____

Monuments of India

A monument is a type of structure or object that is created to commemorate a person, event, or idea. Monuments are typically large and prominent, serving as a symbol of remembrance and significance. They are often found in public spaces, such as parks or city squares and can be made of various materials such as stone, metal or concrete. Monuments can take many forms, including statues, obelisks, memorials and plaques.

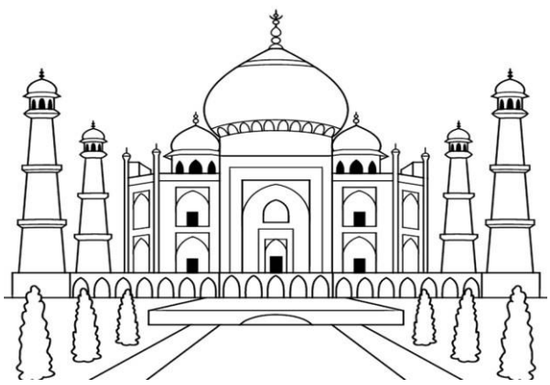

- **Identify the monuments and colour it-**

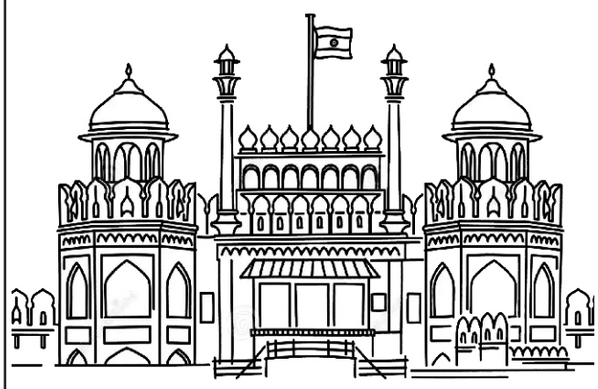

It changes color depending on the time of day, it appears pinkish in the morning, milky white in the evening, and golden at night under moonlight. The four minarets surrounding it are slightly tilted outwards to prevent them from collapsing onto the main tomb in case of an earthquake.

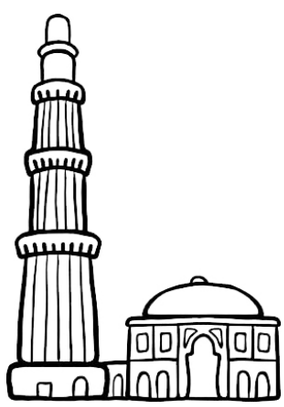

It's walls are made of red sandstone, giving it its distinctive color and name. Inside the fort, there is a marble balcony known as the "Diwan-e-Khas" where the emperor would address the public and hold private meetings.

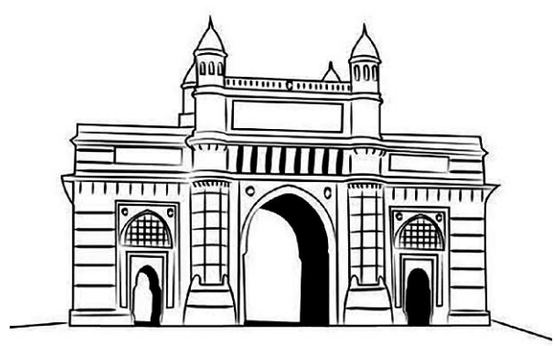

It is a magnificent tower located in Delhi, India. It was built in the early 13th century by Qutb-ud-din Aibak, the founder of the Delhi Sultanate. The tower is constructed of red sandstone and marble. It is an iconic symbol of Delhi's rich history and architectural heritage.

It was not built by Indian architects but by British architects in 1924 to commemorate the visit of King George V and Queen Mary to Bombay (Mumbai). Ironically, the last of the British troops to leave India passed through the Gateway of India in a ceremony marking the end of British rule in 1948.

Do you know?

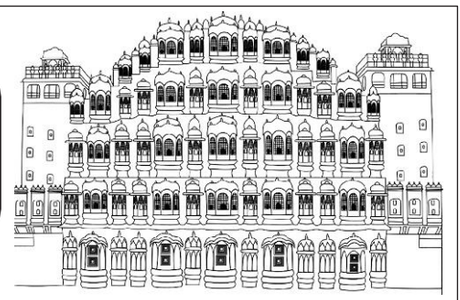

Hawa Mahal: Known as the "Palace of Winds" in Jaipur, the Hawa Mahal was showcased in the Bollywood movie "Bajrangi Bhaijaan," starring Salman Khan and Kareena Kapoor Khan.

- **Hawa Mahal was built by whom and in which year?**

  1. _____

  2. : _____

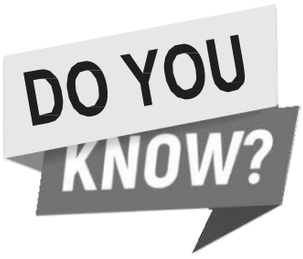

India Gate was originally known as the All India War Memorial. It was built to honor the soldiers of the Indian Army who lost their lives fighting for the British Indian Empire in World War I and the Third Anglo-Afghan War. The names of more than 13,000 Indian and British soldiers killed during these conflicts are inscribed on the gate.

- **Who designed the India Gate?**

  a) Sir Herbert Baker
  b) Sir Edwin Lutyens
  c) Sir Gertrude Jekyll
  d) Sir Euan Wallace

Match the picture to the given monument-

1) Five Rathas a)

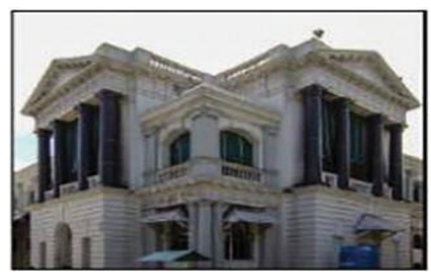

2) St. George Fort b)

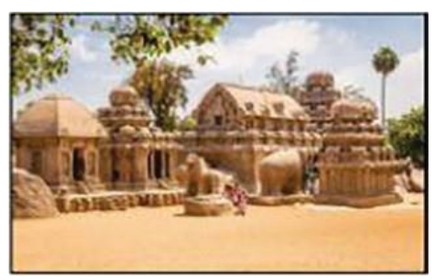

3) Gingee King fort c)

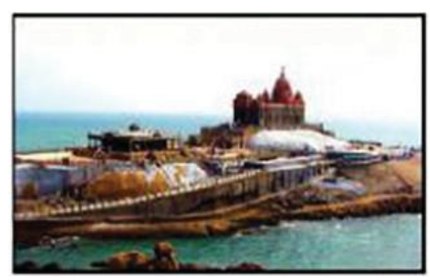

4) Vivekananda Rock d)

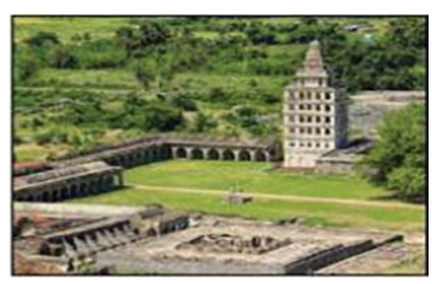

DID YOU KNOW

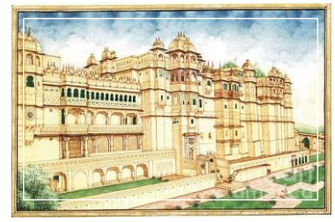

One notable Hollywood movie shot at a monument in India is "The Best Exotic Marigold Hotel," which was filmed partly at the Udaipur City Palace in Rajasthan, India.

Can you guess where these temples are located with the help of clue box?

Link- https://www.pw.live/blogs-knowledge-bank/state-wise-famous-temples-in-india

Tamil Nadu Odisha	Punjab Uttarakhand	Delhi Odisha

TEMPLE		NAME OF STATE
Golden Temple	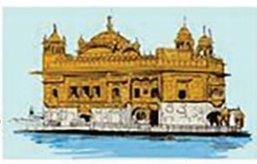	.....
Konark Temple	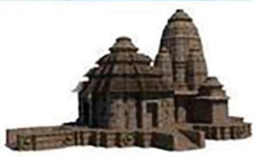	.....
Kedarnath Temple	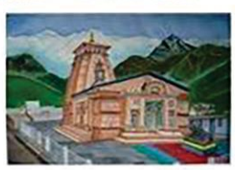	.....
Rameshwar Temple	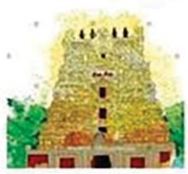	.....
Akshardham Temple	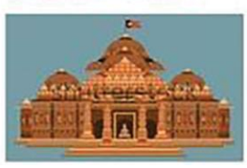	.....

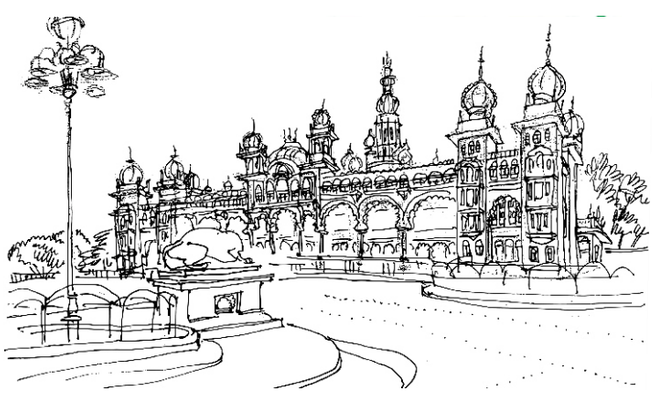

has been featured in several Indian films. One notable example is the song "Ghar More Pardesiya" from the movie "Kalank," which was filmed within the stunning interiors of the Mysore Palace.

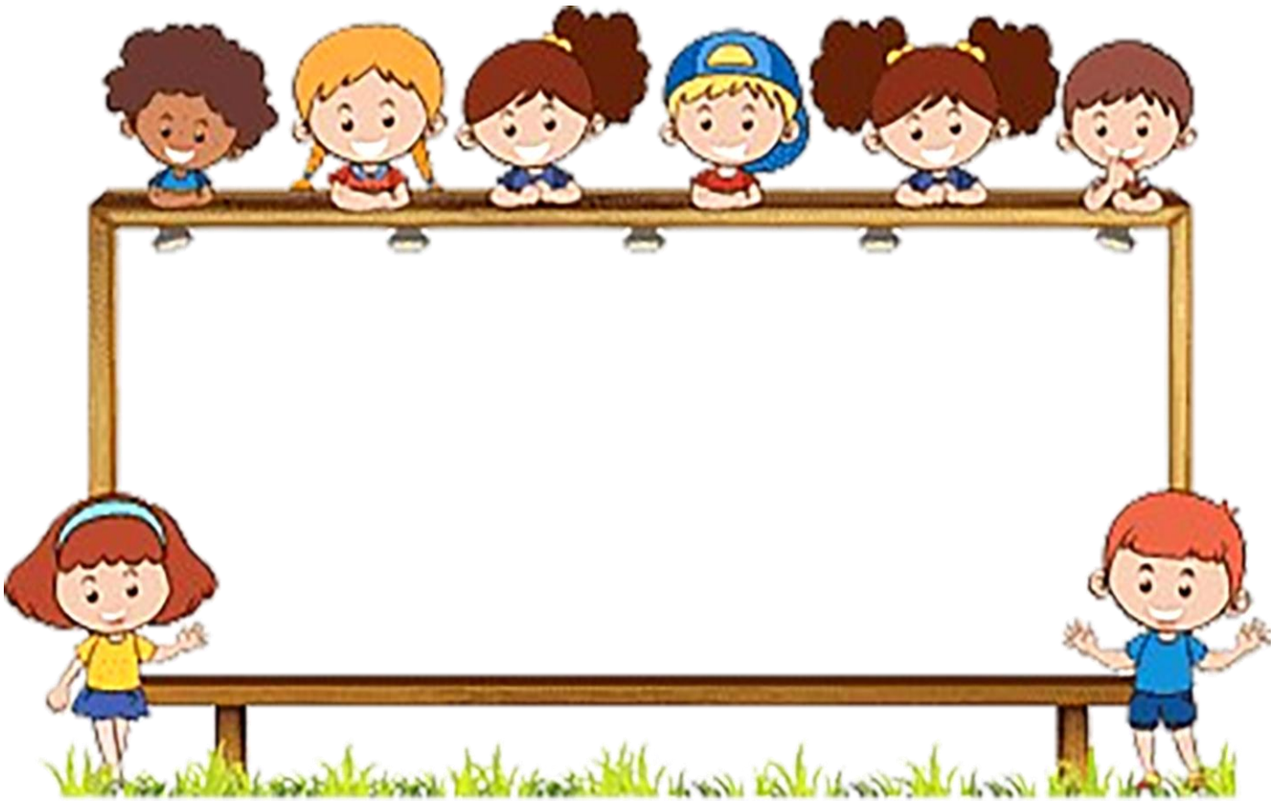

You would have certainly visited many places with your family in the vacation. Could you please share a photograph of a monument you visited or planning to visit with your family, along with an interesting fact about it.

Write a fact about the monument.

_____

_____

_____

_____

_____

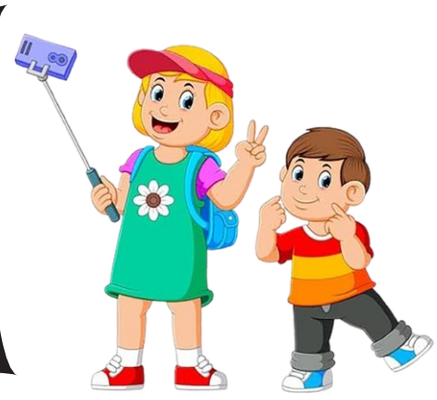

Visit the website and collect information about the monuments of India which comes under the World Heritage Sites of UNESCO. (Any four)

(**Link-** https://whc.unesco.org/en/statesparties/in)

_____ _____

_____ _____

RESEARCH WORK

Know your city-

Jagdalpur has a great significance in history. There are many beautiful, temples and monuments in Jagdalpur. This summer vacation visit Danteswari Tample Fort and Chitrakoot Shiva Temple, collect information about these places and write about it. (Any one)

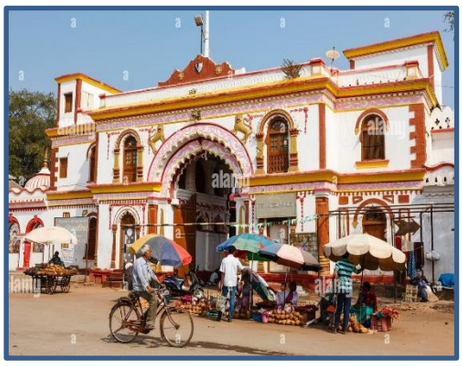

OR

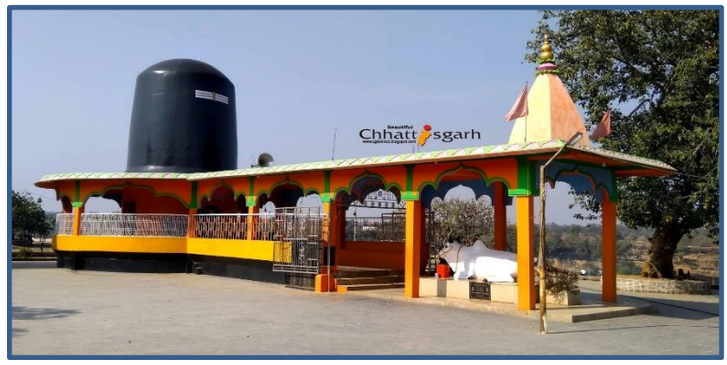

_____

_____

_____

_____

_____

Solve the Crossword

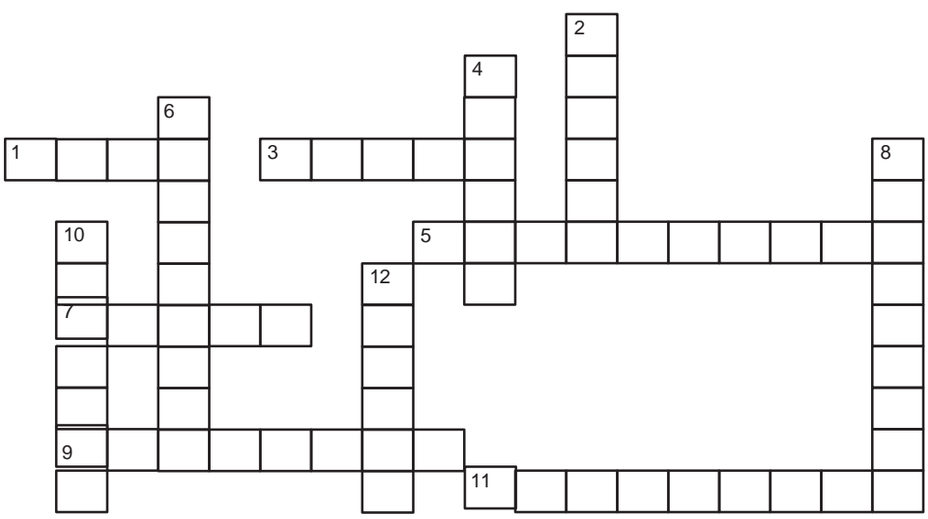

ACROSS

1. Where is Taj Mahal situated?
3. Where is Qutub Minar situated?
5. Where is Ajanta and Ellora Caves situated?
7. Where is Jantar Mantar situated?
9. Where is Golden Temple situated?
11. Where is Golconda Fort situated?

DOWN

2. Where is Sun Temple situated?
4. Where is Hawa Mahal situated?
6. Where is Rang Mahal Palace situated?-
8. Where is Charminar situated?
10. Where is Meenakshi Temple situated?
12. Where is Gateway of India situated?

Sustainable Development Goals (SDG's) were launched by United Nations Secretary General **Ban ki - Moon in 2012.** In 2015, World leaders agreed to few goals for a better world by 2030.
These goals have the power to end poverty, fight inequality and stop climate change.

Sustainable Development Goal 2 - Zero Hunger

The Zero hunger vision reflects five elements from within the SDG's, which taken together, can end hunger, eliminate all forms of malnutrition and build inclusive and sustainable food systems.

Match the logo with the targets.

Logo		Target
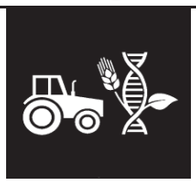		1. Universal access to safe and nutritious food.
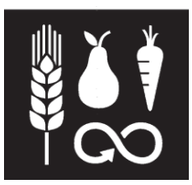		2. End all forms of malnutrition.
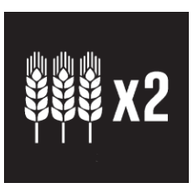		3. Sustainable food production and resilient agricultural practices.
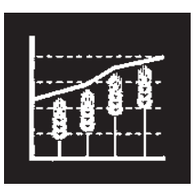		4. Maintain the genetic diversity in food production.
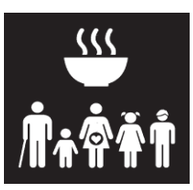		5. Double the productivity and incomes of small scale food producers.
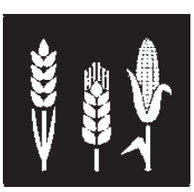		6. Invest in rural infrastructure agricultural research, technology and gens banks.
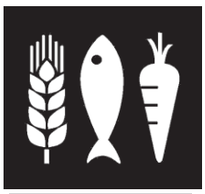		7. Prevent agricultural trade restrict market distortions and export subsidies.
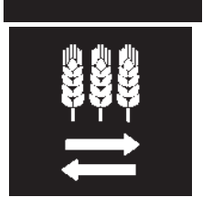		8. Ensure stable food commodity markets and timely access to information.

To solve this please log on to **www.globalgoals.org**

Make a small video on Sustainable Development Goal 2 (Zero Hunger) and share on flipgrid link provided by Class Teacher

Do you know? **World Food Day is celebrated on 16th October.**

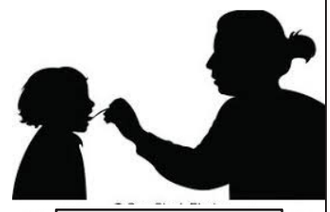

When Nelson Mandela was a prisoner in South Africa, he spent hours gardening every day. He grew vegetables, often in oil drums cut in half. He had about 900 plants at one point. It helped him to improve his own diet and that of the other prisoners, even the prison wardens!

If there is enough food on Earth to feed every one, why do people still go hungry?

Choose the country from the list and put them into correct category of prevalence of undernourishment in the total population (in percent) according to Hunger Map 2021.

Afghanistan, Brazil, Egypt, Peru, India, Kenya, Iraq, Madagascar, Zimbabwe, Bolivia, Canada, South Africa

Percent	Prevalence of undernourishment	Countries
<5%	Very low	_____
5-14.9%	Moderately low	_____
15-24.9%	Moderately high	_____
25-34.9%	High	_____
35 and over	Very high	_____

Fill in the blanks with appropriate alphabets to find out the causes of hunger (Take the help of hints given next to it)

Causes of hunger	**Hints**
1. P _ _ E _ _ Y	(Majority of the world's poor are unable to feed themselves and their family).
2. C _ I _ _ T _ C _ _ NG _	(Rising temperatures and increased rainfall is wreaking havoc in poor communities).
3. A _ _ IC _ _ T _ R _	(Poor farming skills, lack of basic tools, seeds etc.lead to large number of people going hungry).
4. DI _ _ _ S _ A _ _ I _ _ N _ _ S	(It makes individuals weak and unable to work/go to school).
5. G _ _ D _ R _ NE _ _ AL _ _ Y	(More women than men are suffering from the effects of hunger as men are given priority over women)
6. F _ _ DW _ S _ E	(1 million tonnes is done in IRELAND each year)

Some times we leave some amount of food in our plate uneaten and it goes waste. Do you think it is right to do so? Why / Why not ?

Speak few lines on "World Food Day" and upload the video on 'Flipgrid'.
(Respective Teacher will share the link for same)

Example of other kids in action : Justin David Faundo from Philippines, Bilasan from Syria.
Weblinks : www.globalgoals.org, https://www.undp.org, https://www.wfp.org, www.sdgfund.org

SKILL BUILDING ACTIVITY

Critical Thinking

The Qqqqqooooo

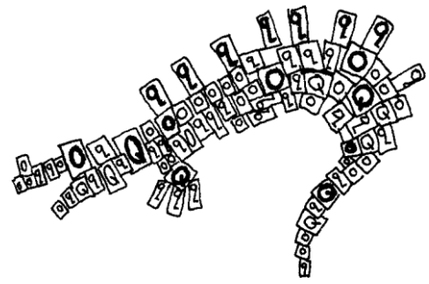

What's a Qqqqqooooo? It's a make-believe creature made from letters. Make a letter creature of your own. It can be a real animal or a make-believe one.

Here's what you'll need:

old newspapers or magazines pen or pencil glue scissors construction paper

Here's what to do:

1. Pick any two letters from news papers/magzines.
2. Cut a pile of these letters from old newspapers or magazines.
3. Put the letters together to make a creature. When you like the way they look, glue the letters down in the frame on this page.

Try This!

Introduce Your Creature Give your creature a name and write a brief description of it, including where it lives, what it eats, and what makes it special.

Self-Reflection Sheet

(This self-reflection sheet is to be filled by the children)

How I felt during the activity.

Aha! moment	**What I learnt**
Challenges	**What support do I need**

Holiday Homework
Subject – Hindi

1. भाषा सेतु से पाठ 4,5 को धारा प्रवाह पढ़ने का अभ्यास करें।
2. 5 संज्ञा शब्द और 5 सर्वनाम शब्दों का फ्लैश कार्ड बनाइए।
3. सुलेख लिखिए रोज दो पेज।

Holiday Homework
Subject – Mathematics

1. Practice chapter page no from 16 to 18 and 26 to 28in your copy.
2. Write and learn Roman number from 1 to 30.
3. Practice chapter 2 page no 43 in your copy.

Holiday Homework

Subject - English Grammar

Q1. Learn definition of chapter 1
Q2. Do the given worksheets
QA) Rearrange the words to make sentences

1. Is my name John.
2. the she morning in yoga does.
3. ride a bike enjoys he.
4. ice cream I love eating.
5. always late he is for class.

Q2. Tick the sentences

1. The mouse is eating cheese.
2. Left the field.
3. This pen belongs to Mahima
4. The cat is running after the mouse.
5. in the garden.

Q3. Arrange in alphabetical order

1. Sat, mat, pat,dad, fat
2. Tall, pony, sorry,fan, merey
3. Papa, bye, love, you, two
4. Weep, keep, sleep, leap, and reap
5. Eat, beat, seat,treat, near

Reader
Q1. Learn word meaning and question answer from chapter 1 and 2
Q2. Read chapter 1 and 2
Q3. Write 5 lines on "EVERYDAY THINGS "you do

Holiday Homework

Subject – Social Science

1. Visit the grandparent's home and allow the children to interact with them. Their love and emotional support are crucial for your children. Capture these moments with a photograph.

2. Share stories from your childhood and your family's history with your child. Ask them to write one such story in the notebook.

3. Teach them some traditional folk songs. (At least one). Student will write the song in his holiday's homework notebook.

Holiday Homework

Subject – EVS

1. Make a list of all the non-living things and living things. Collect the pictures of these things and paste them in your note book.
2. Draw a plant on a chart paper and label its parts.
3. Collect 5 fallen leaves forma garden. Compare their margins and label the parts of the leaf. Why should we not pluck leaves of Plant?

Summer enjoyment sheet to be submitted to the Class Teacher by 1st July 2024